Spatial Aptitude

Self Study

- When you are done with all the problems, check your answers against the Answer Key.

Source: *Master the Mechanical Aptitude and Spatial Relations Test*, 6th Edition, Mark Alan Stewart, Arco, 2004

© PGW, 2008

Directions

- Each question in this program consists of a numbered picture showing a solid shape and a set of four lettered cut up pattern pieces. For each question, choose the combination of cut-up pieces that, when put together, will make up the shape shown. Pieces may need to be turned around or turned over to make them fit.

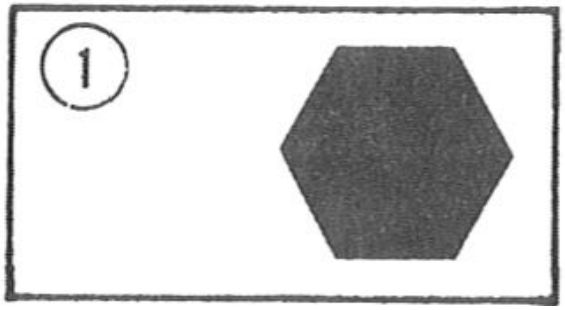
1

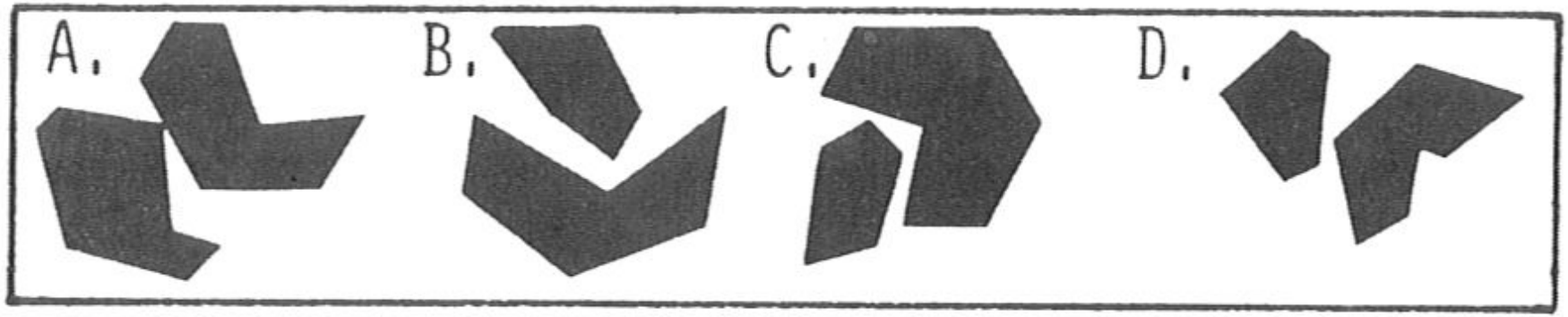
A.
B.
C.
D.

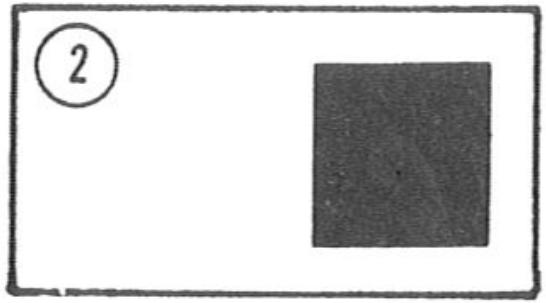
2

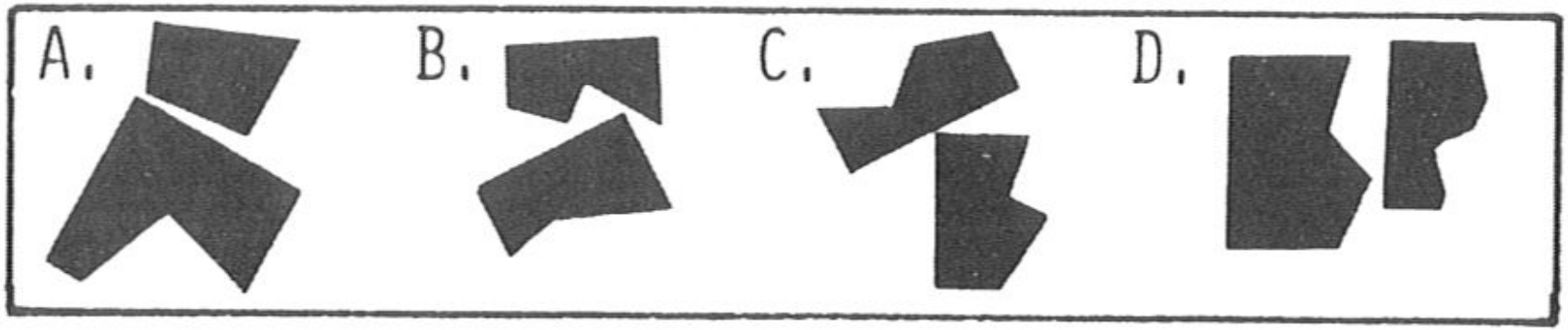
A.
B.
C.
D.

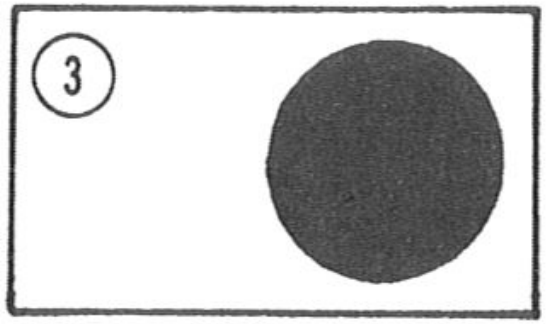
3

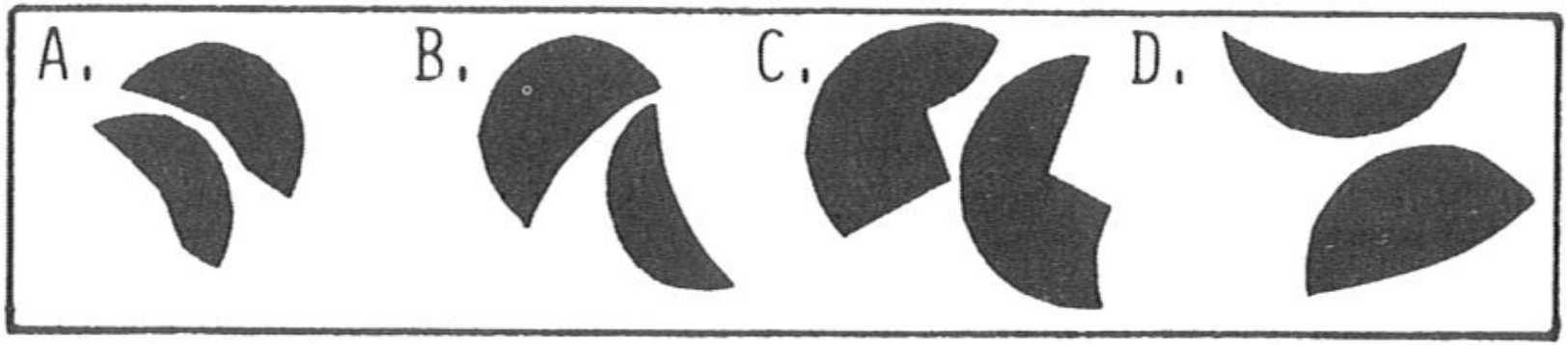
A.
B.
C.
D.

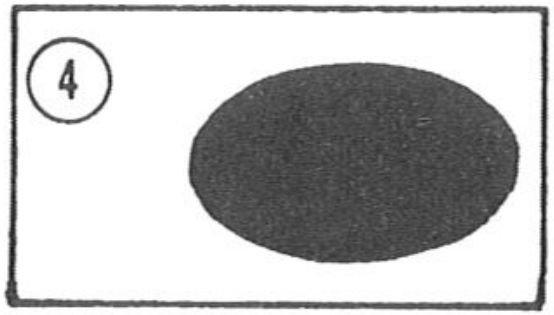
4

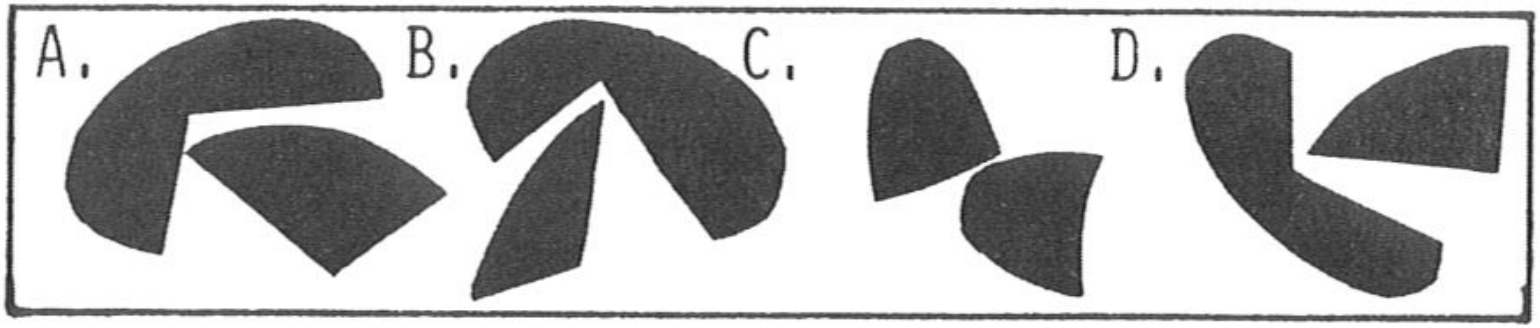
A.
B.
C.
D.

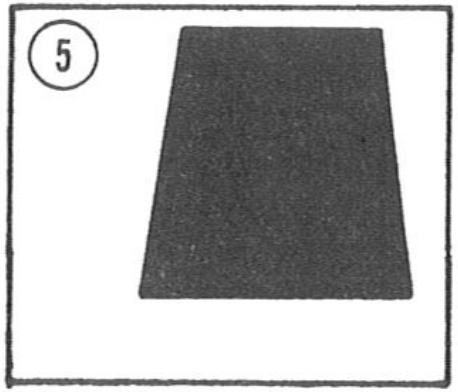
5

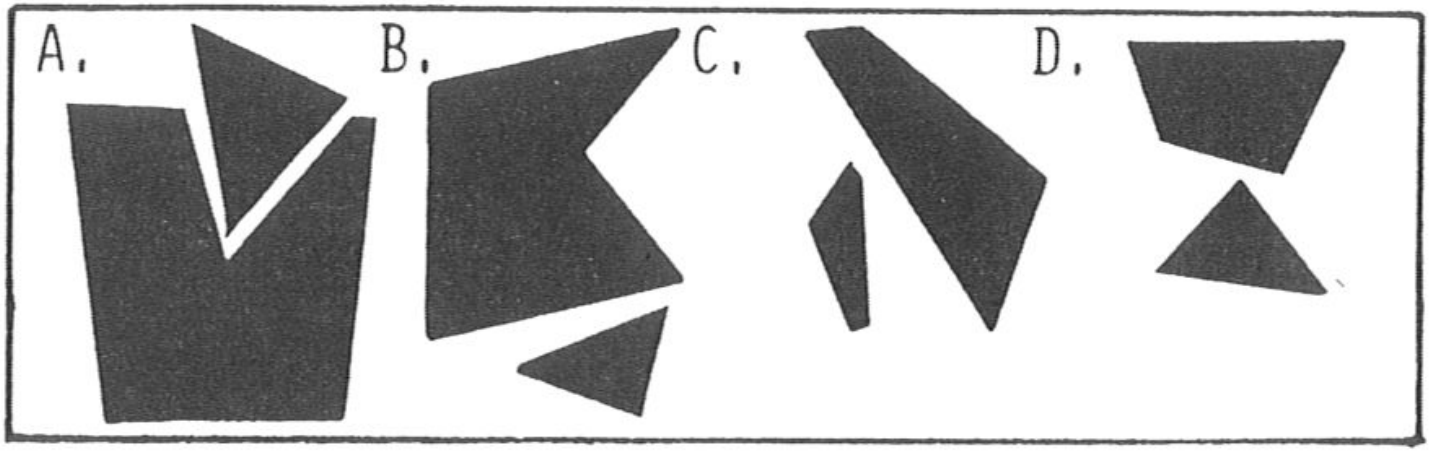
A.
B.
C.
D.

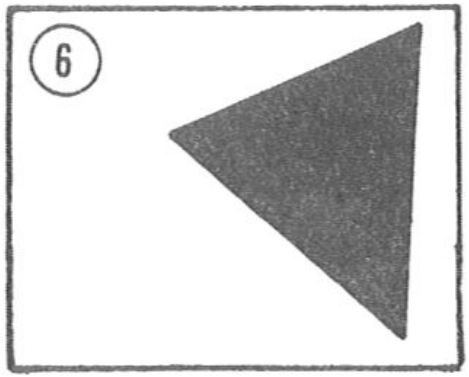
6

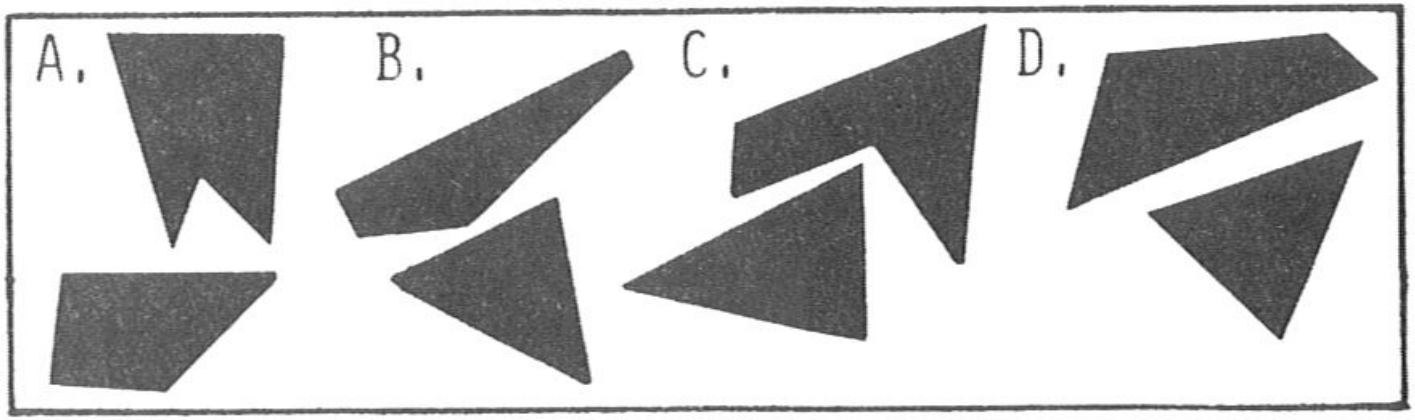
A.
B.
C.
D.

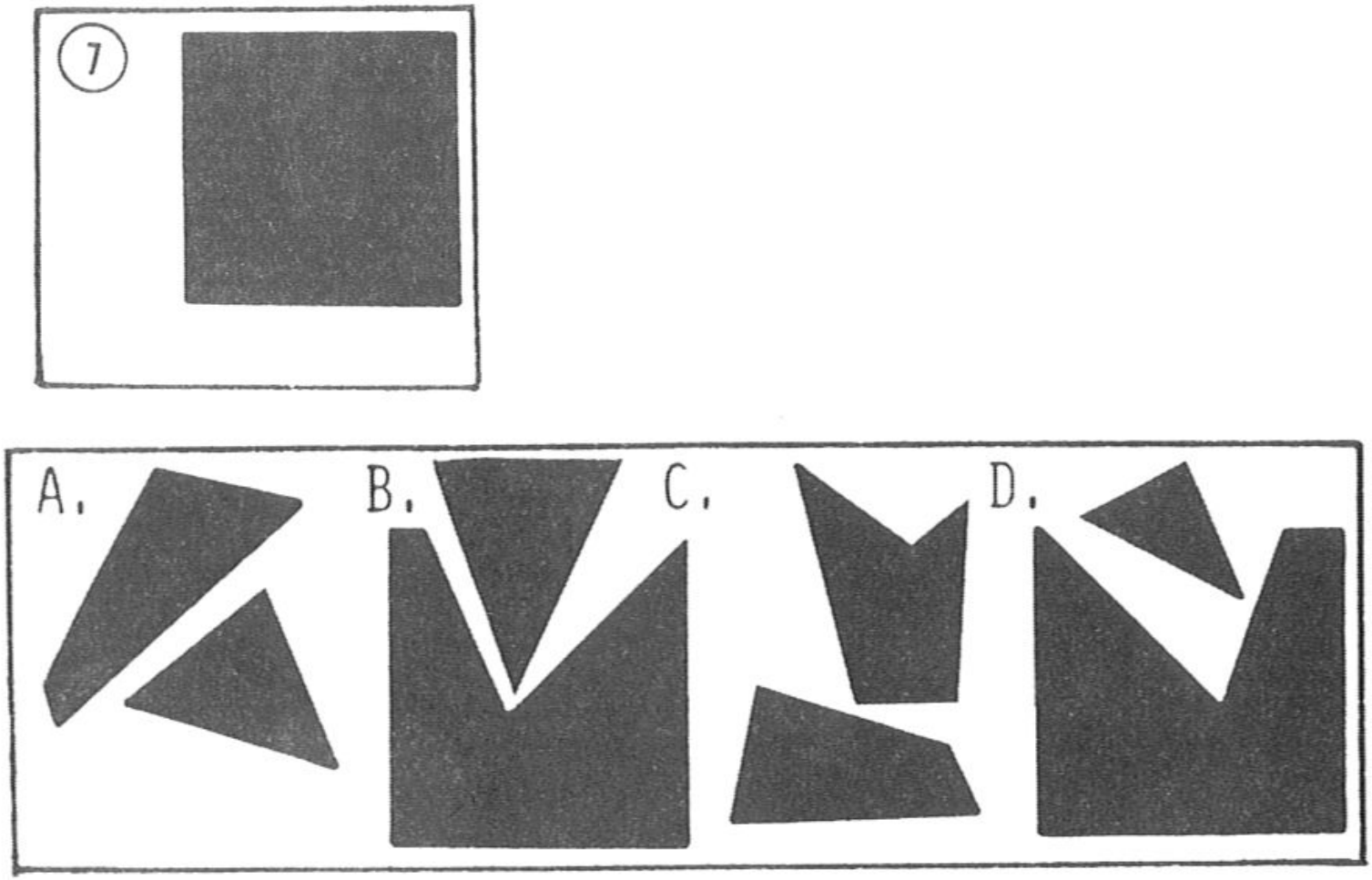
7
A.
B.
C.
D.

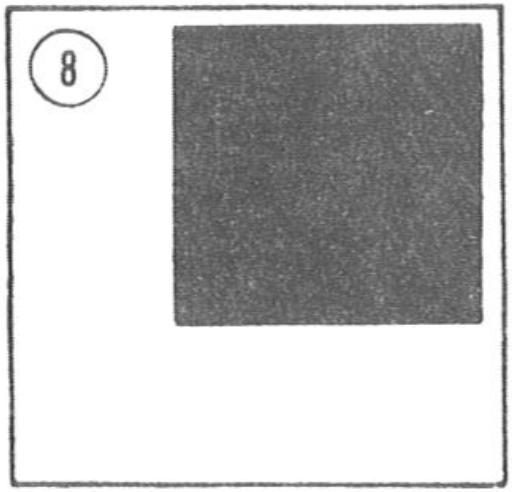
8

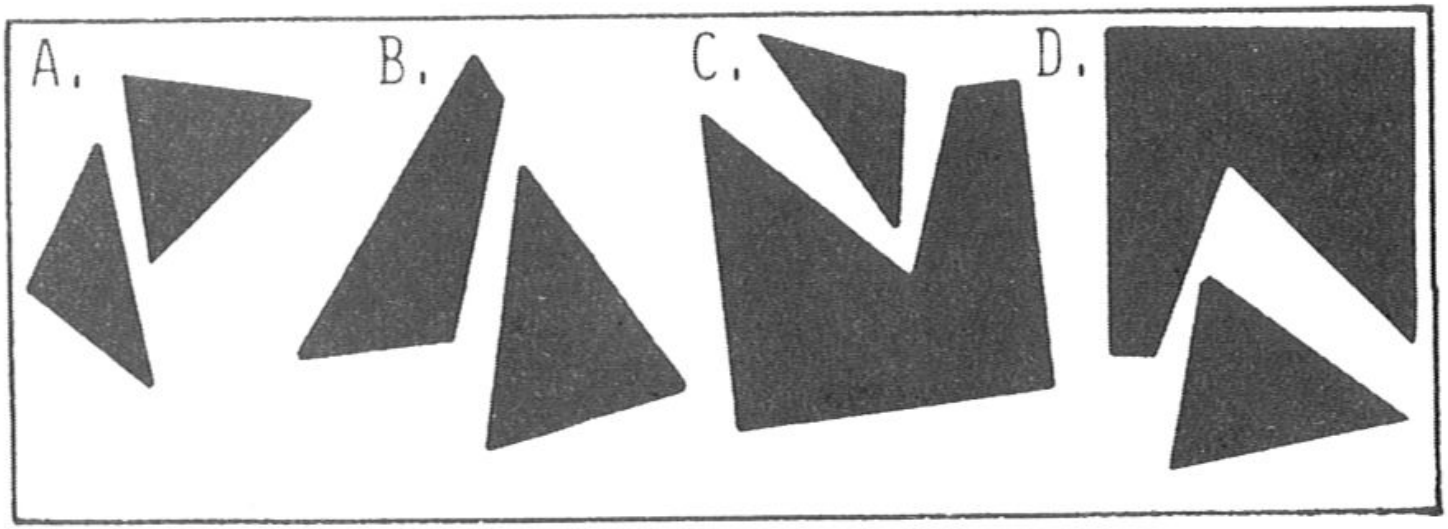
A.
B.
C.
D.

Answer Key

1. a
2. a
3. c
4. a
5. a
6. d
7. b
8. d

Explanation

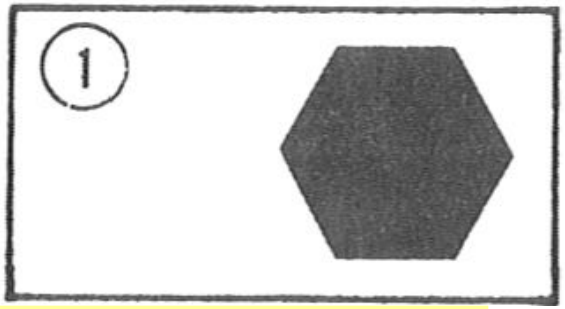

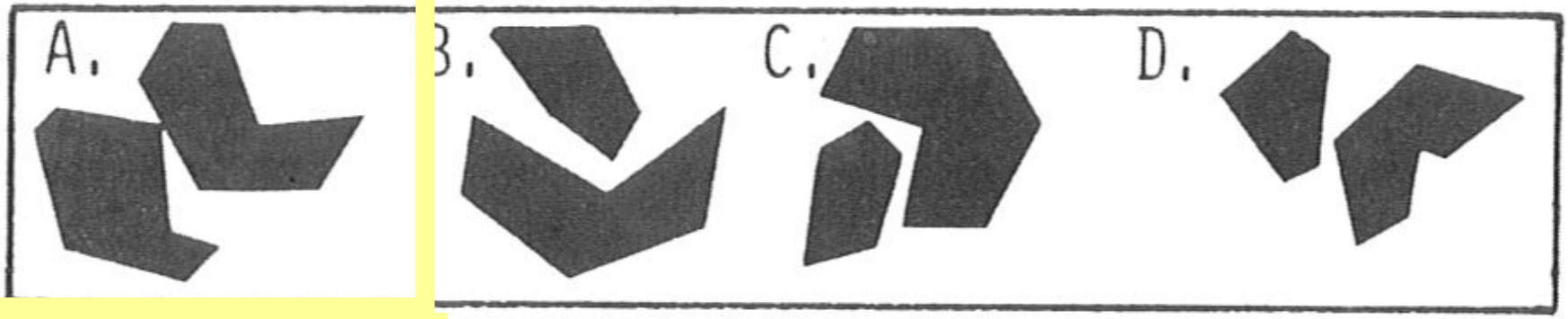

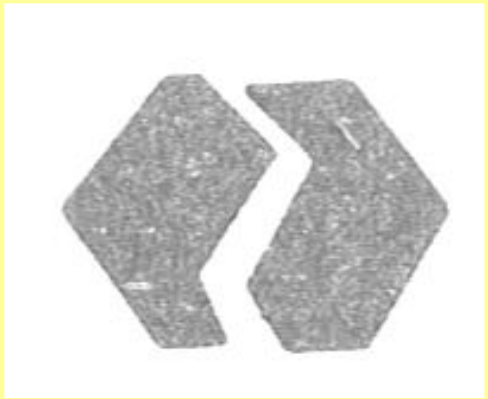

Explanation

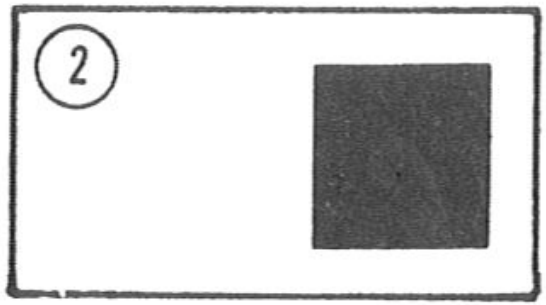

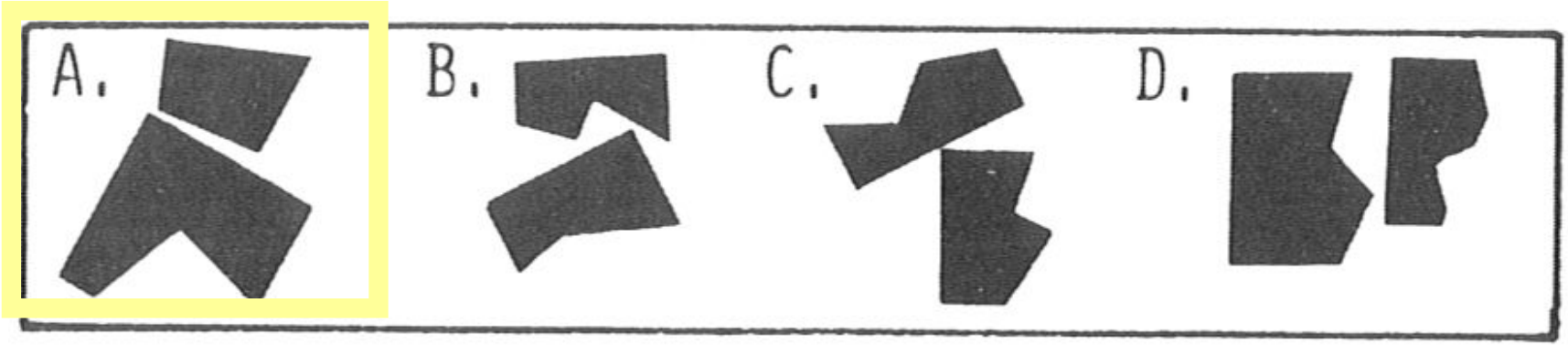

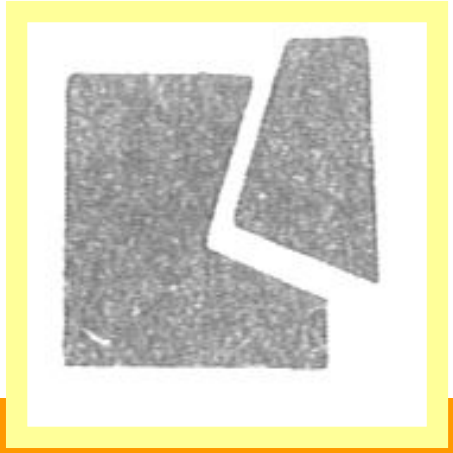

Explanation

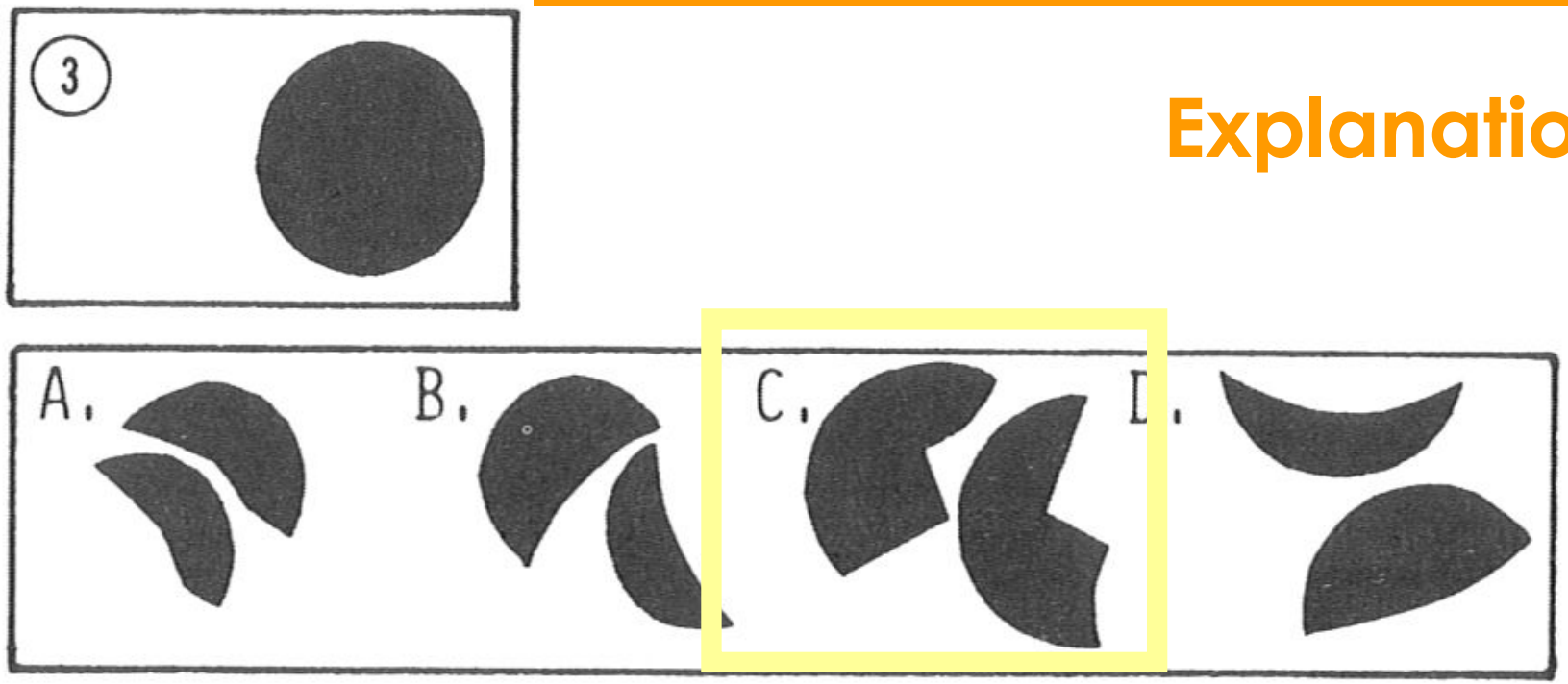

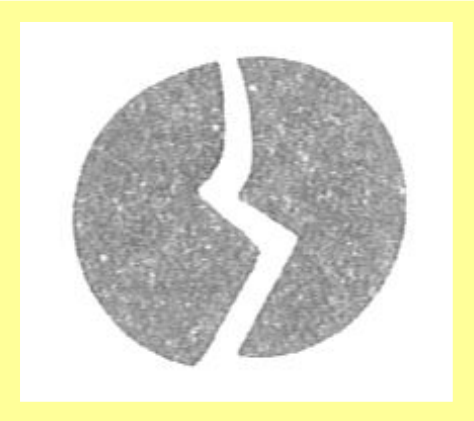

Explanation

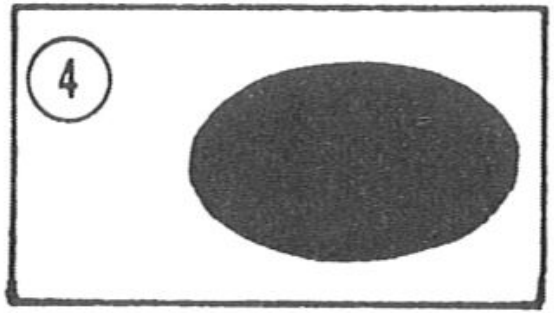

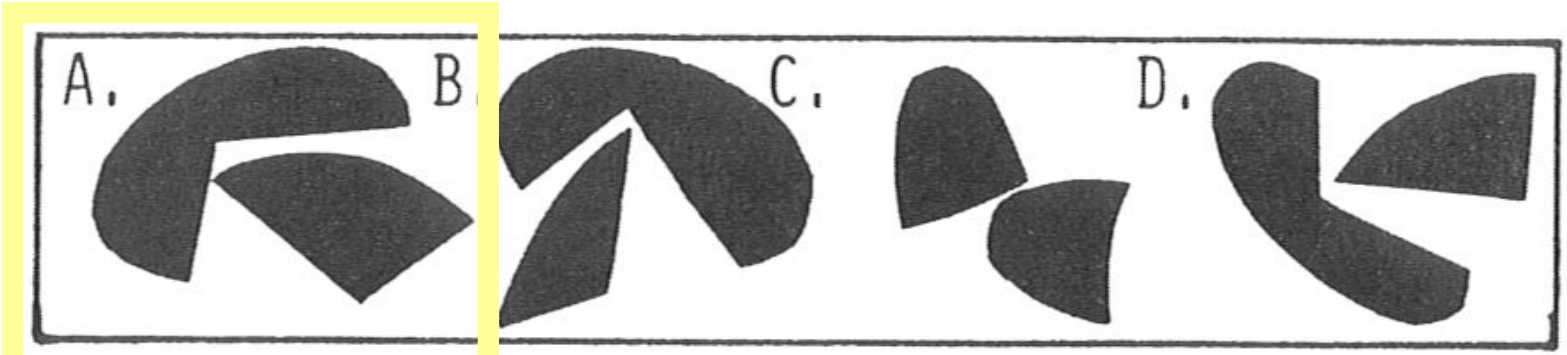

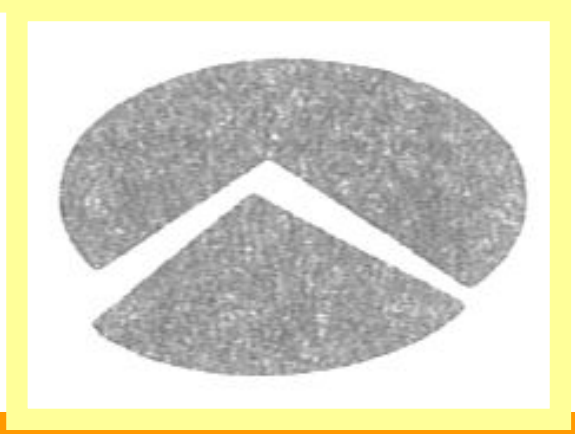

Explanation

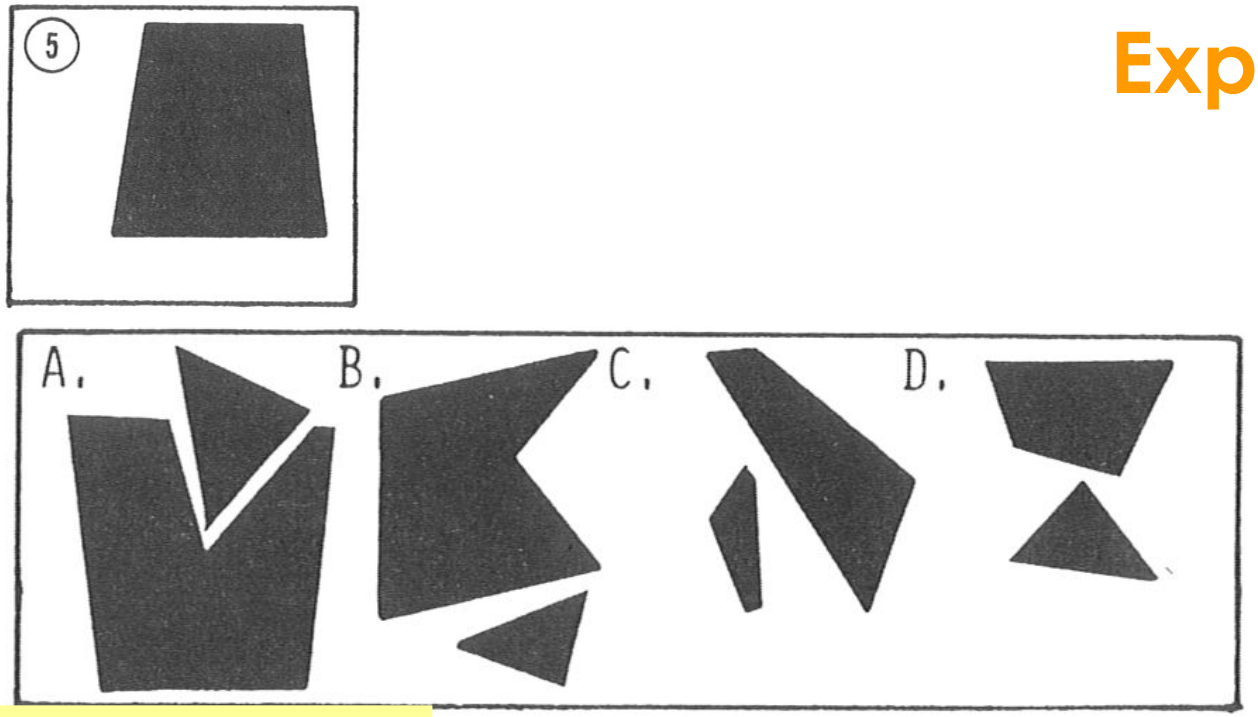

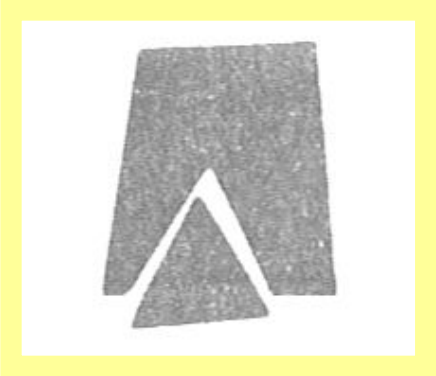

Explanation

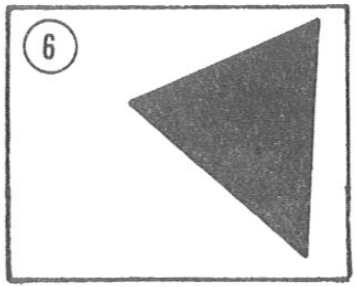

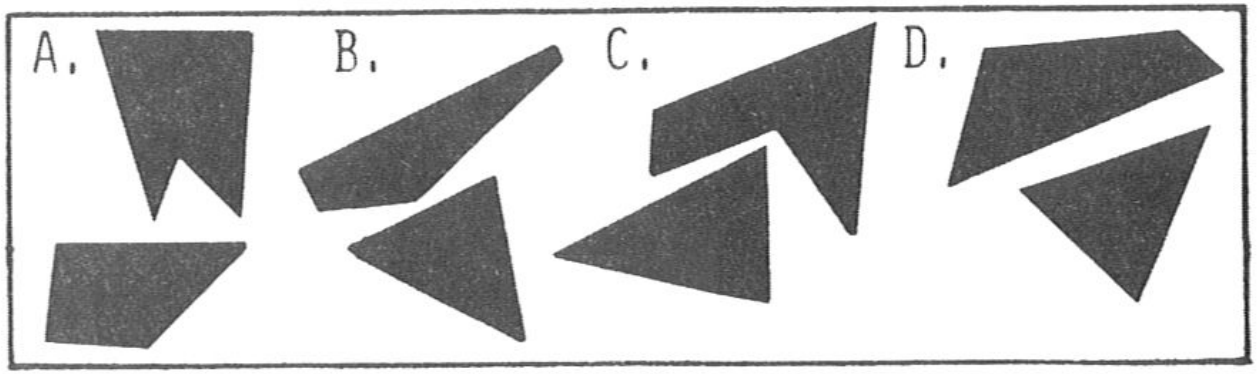

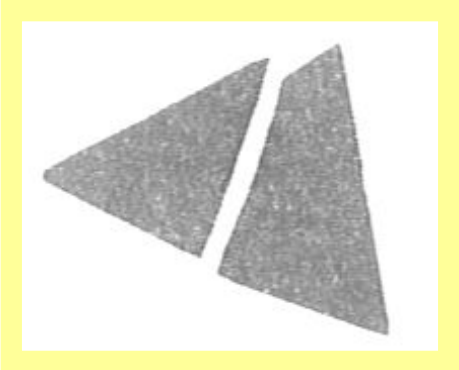

Explanation

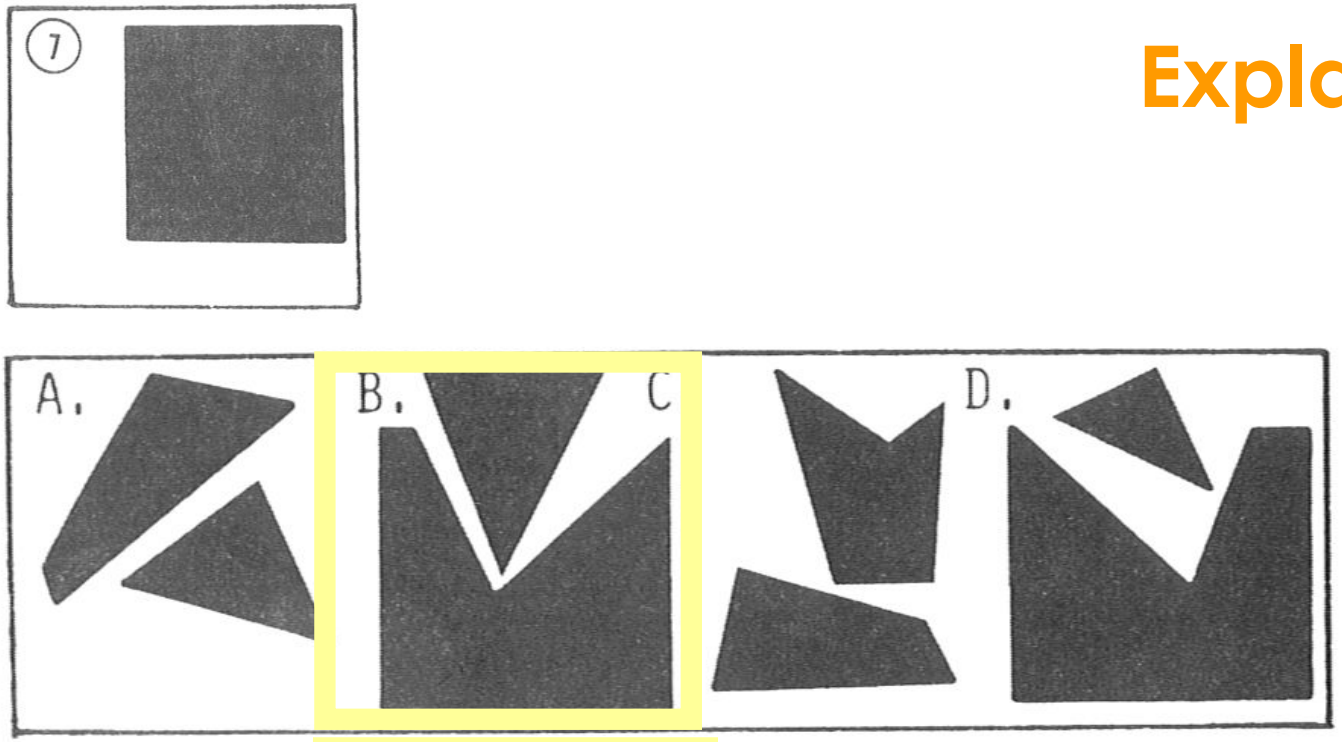

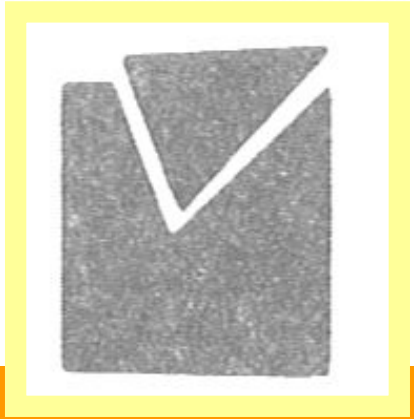

Explanation

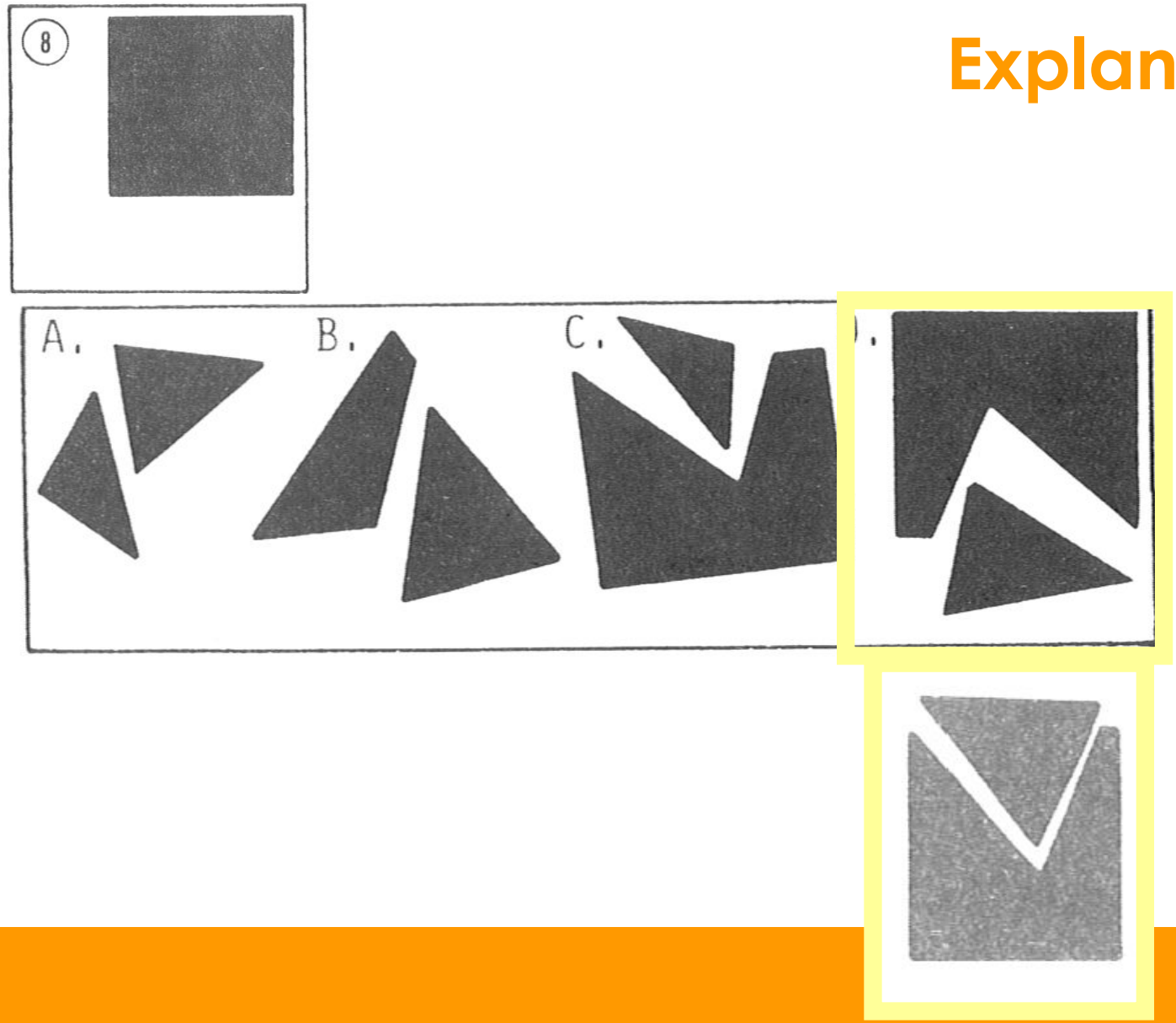